Domino magic square

Written by Liz Gibbs

The Busy Lizzie Maths Library

Domino magic square

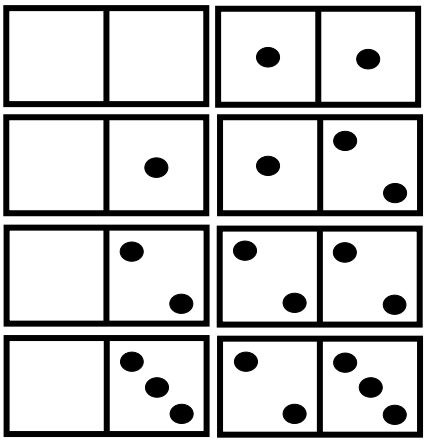

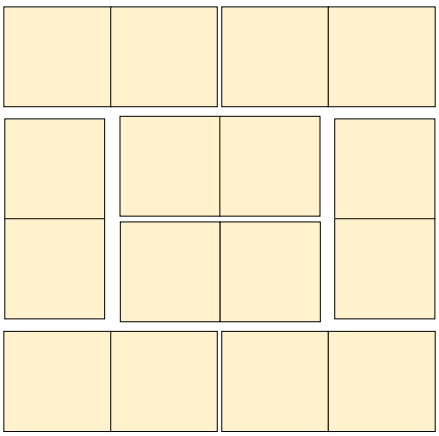

Can you put these dominoes into a square arrangement, where every column, row and diagonal adds up to 5?

© www.thebusylizzie.co.uk 2020

Domino magic square: solution

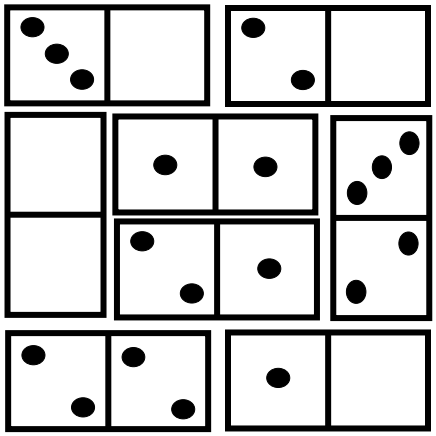

© www.thebusylizzie.co.uk 2020