Make 25

Written by Liz Gibbs

The Busy Lizzie Maths Library

Make 25

Here are three squares. Can you link and use the boxes only once to make a sum of 25? How many ways can you find?

1	7	4
9	2	3
8	5	6

4	3	6
8	5	2
1	9	7

3	5	2
9	4	7
6	1	8

© www.thebusylizzie.co.uk 2020

solution

Make 25

Here are three possible solutions for the first square.

1	7	4
9	2	3
8	5	6

1	7	4
9	2	3
8	5	6

1	7	4
9	2	3
8	5	6

© www.thebusylizzie.co.uk 2020

solution

Make 25

Here are three possible solutions for the second square.

4	3	6
8	5	2
1	9	7

4	3	6
8	5	2
1	9	7

4	3	6
8	5	2
1	9	7

© www.thebusylizzie.co.uk 2020

solution

Make 25

Here are three possible solutions for the third square.

3	5	2
9	4	7
6	1	8

3	5	2
9	4	7
6	1	8

3	5	2
9	4	7
6	1	8

© www.thebusylizzie.co.uk 2020